Exercise 1

Write *bar chart, graph* or *pie chart* in each gap.

1 This is a …… , which shows how a company's annual sales are divided among the four quarters.

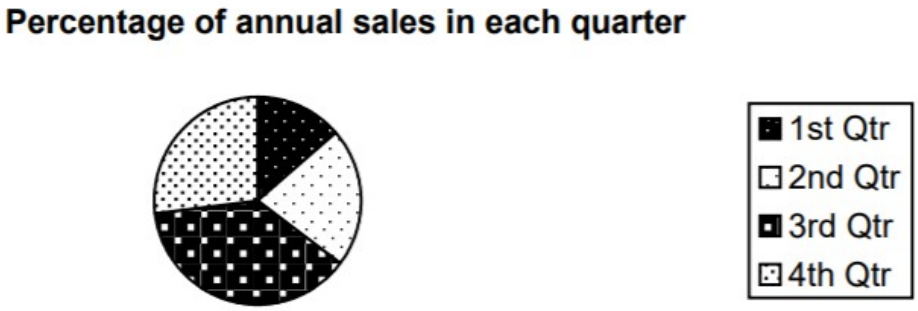

2 This is a …… , which shows a company's share price during a one-week period.

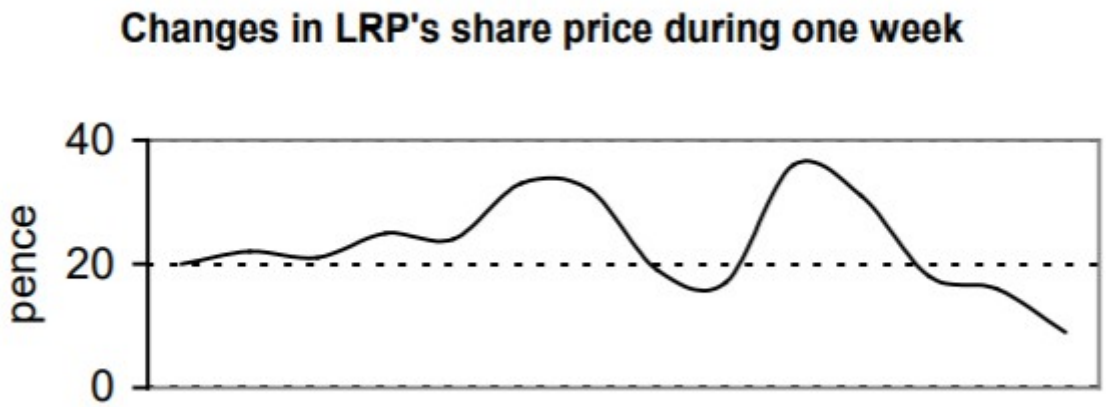

3.

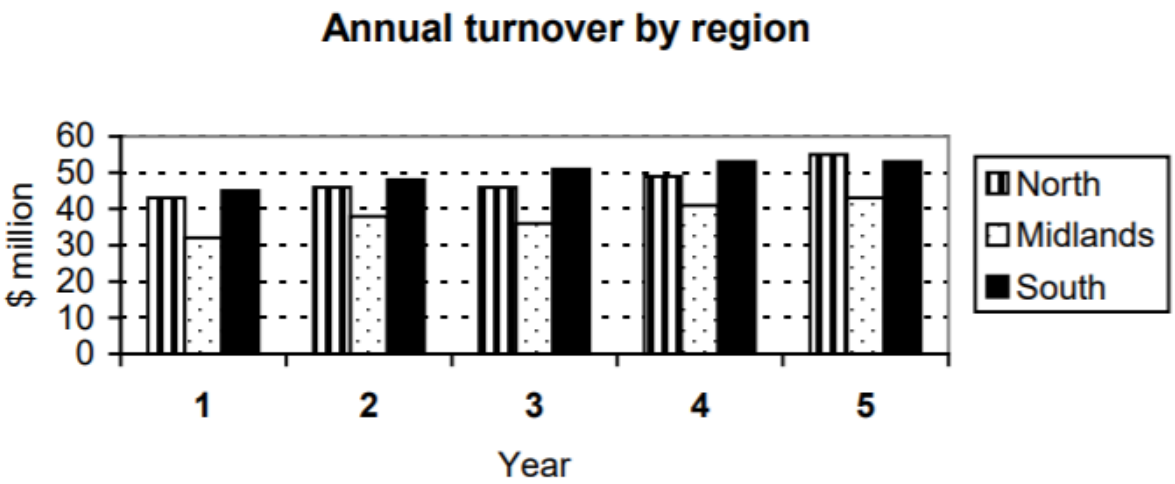

This is a …… , which shows a company's annual turnover in three regions, over a fiveyear period.